Choose any of the 2 below to draw

Make sure to include magnification on your sketches and name based on what it was called.

Set 19: Draw a biological drawing of #3

Set 94: Draw a biological drawing of #3

Set 102: Draw a biological drawing of #3

Set 58: Draw a biological drawing of #7

Set 101: Draw a biological drawing of #3, #7 or #5

Set 104: Draw a biological drawing of #3

Microscopes: Choose one of the 3 specimens and do a biological drawing (you only need to draw one specimen) Do this in the circle on the back of this page and include calculations. Also include a scale.

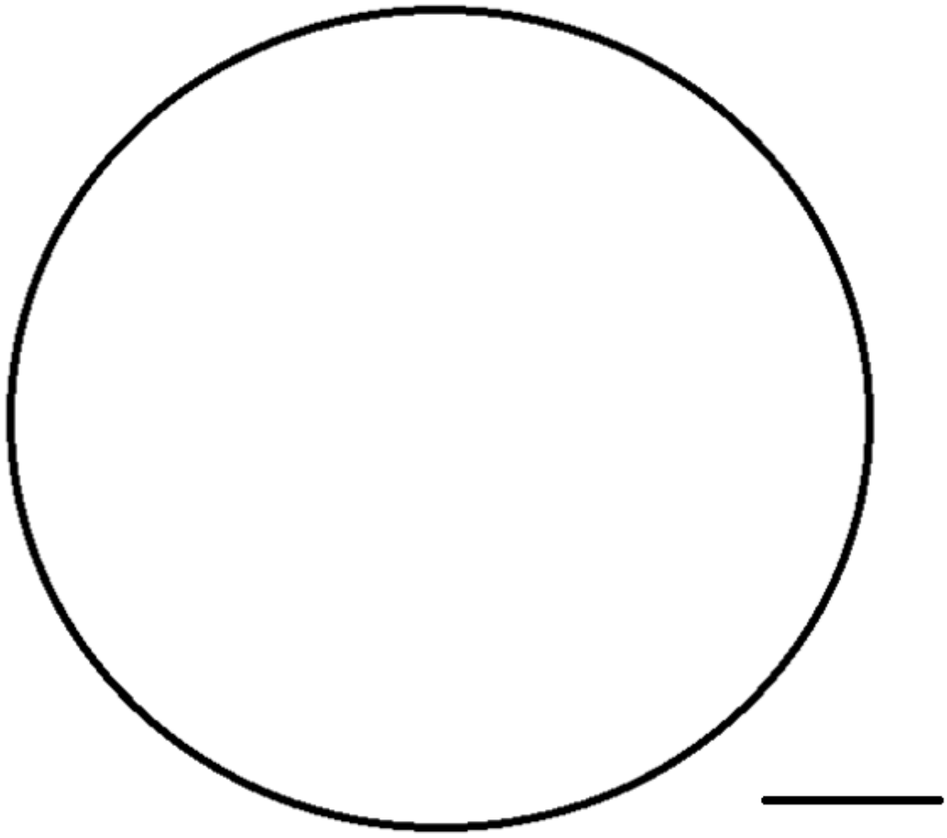

Figure 1.1 _____

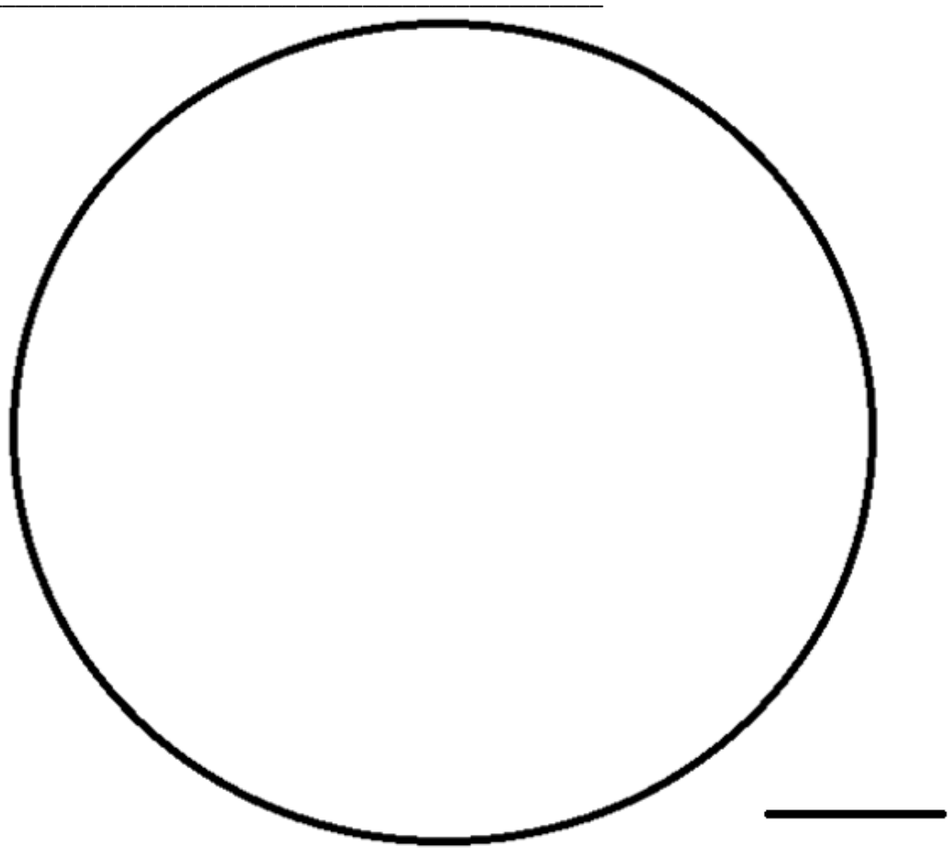

Figure 1.2 _____

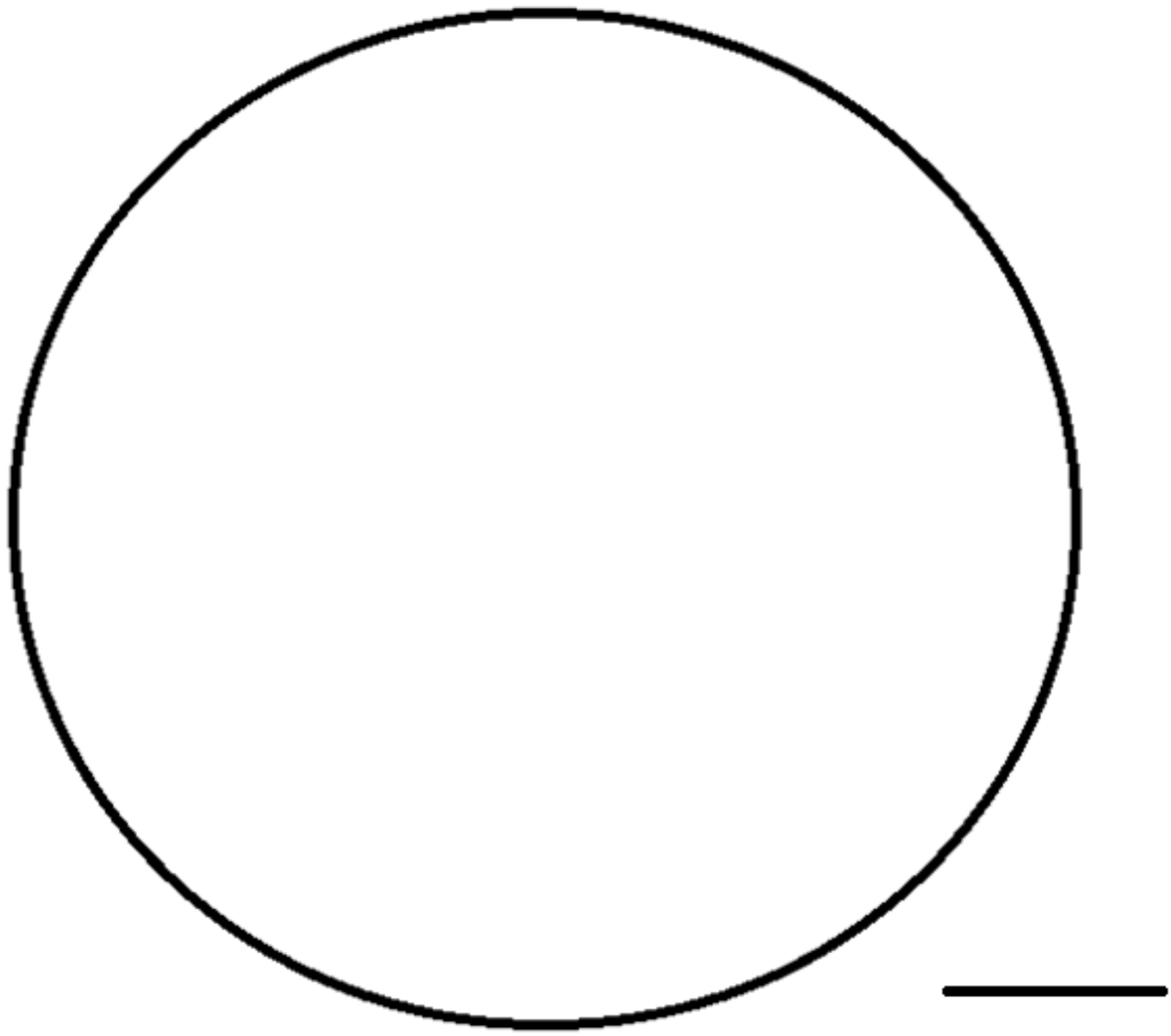

Figure 1.3 _____

Calculations for Field of View.
The field of view of each microscope under low power is 4.4 mm.

My microscope is on Low/Medium/High Power (circle one)